Ludwig-Maximilians-Universität München
Institut für Informatik
Prof. Dr. Matthias Schubert
Felix Borutta

Munich, July 5, 2019

Managing Massive Multiplayer Online Games

SS 2019

Exercise Sheet 10: Path finding and antagonistic search

The assignments are due July 10, 2019

Assignment 10-1 *Path finding*

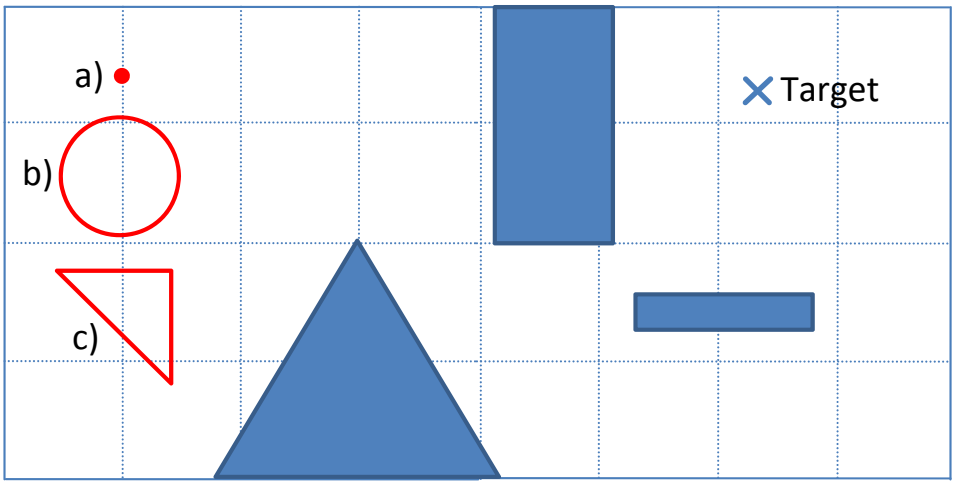

The blue shapes represent obstacles in the field above. In the following we are looking for the shortest path the objects a), b), and c) have to follow to get past the obstacles and to the target.

Hint: To faciliate drawing, vertical and horizontal auxiliary lines are given which have a distance of one unit each.

(a) Draw the visibility graph for the point tagged with a) and determine the shortest path to the target.

(b) Draw the visibility graph for the circle tagged with b), which has a radius $r = 1$, and determine - if possible - the shortest path to the target.

(c) Draw the visibility graph for the triangle tagged with c) and determine - if possible - the shortest path to the target. Assume that the triangle is right and isosceles, with edge length 1.

Assignment 10-2 *Antagonistic Search*

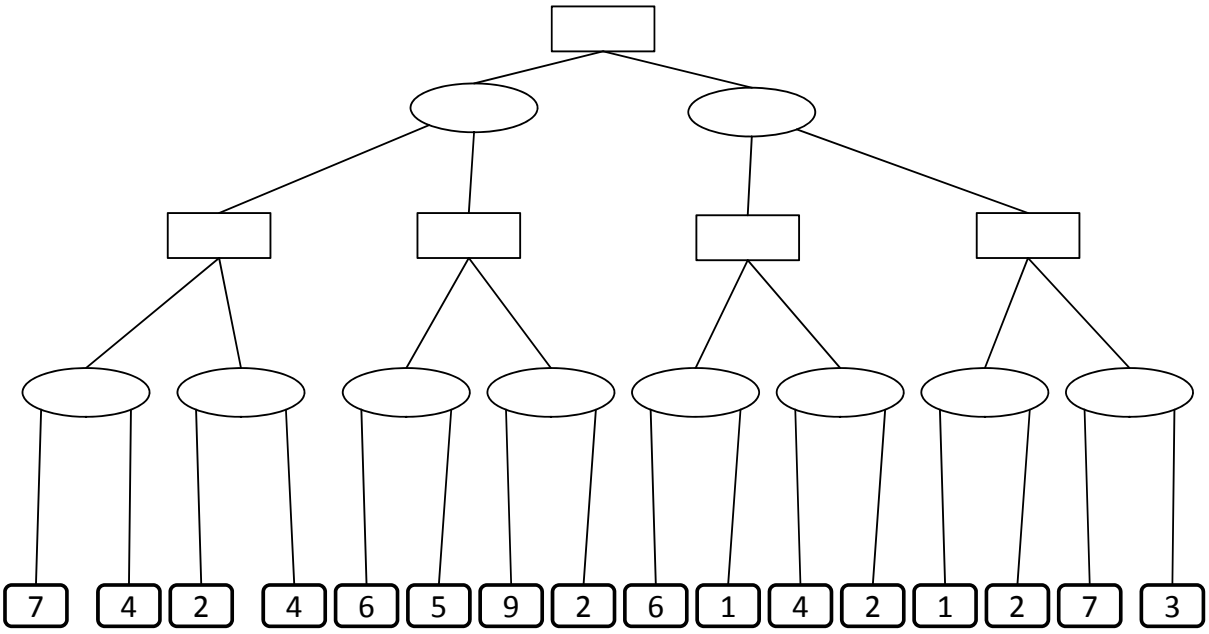

Consider an abstract game in which two players P_1 and P_2 are on turn alternately and can perform one of two actions every turn. At each instance of the game, the game situation GS for each player can be rated with a score function $s(GS, P_i)$, with a higher score implying a better game situation.

In the following we want to decide which is the best possible action for player P_1, who has a turn. First $s(GS_0, P_1) = 0$ holds. The antagonistic search tree below shows a couple of game state scores and all possible actions of P_1 together with all corresponding reactions of P_2.

(a) Which nodes have to be examined if looking for the optimal strategy for P_1 with a MinMax-search and alpha-beta pruning?

(b) Does the order in which the nodes are visited make a difference?

Assignment 10-3 *ELO Scores*

On a player vs player competition ELO Ranking is used to rate the players. Assume $\alpha = 0.07$ and $\beta = 500$. The following players and their ELO Scores are given:

- Player1: 1000
- Player2: 1200
- Player3: 800

During the competition the following outcomes occur in the given order:

- 1 beats 3
- 2 beats 1
- 3 beats 2

(a) Calculate the ELO Scores at the end of the competition.

(b) Would the ELO Scores differ, if the order of the matches were 2 vs 3, 1 vs 3, 1 vs 2 but with the same results?